Equivalent Fractions

These fractions are equivalent. The rectangles are the same. The amount shaded is equivalent.

$\frac{3}{12}$ 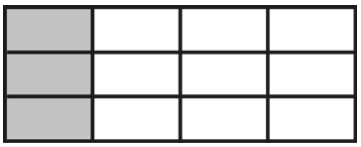 = 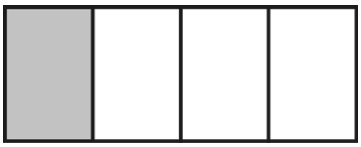 $\frac{1}{4}$

Write the shaded fraction for each rectangle. Cut each section out. Match the rectangles with the equivalent amount shaded and stick each equivalent set together in your book.

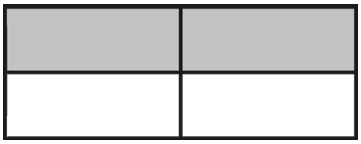 $\frac{}{4}$

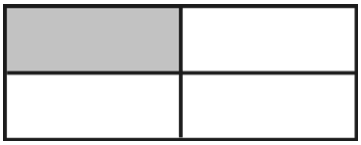 $\frac{}{4}$

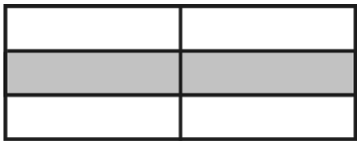 $\frac{}{6}$

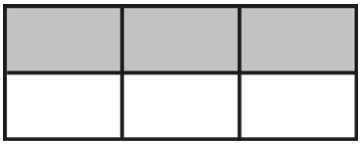 $\frac{}{6}$

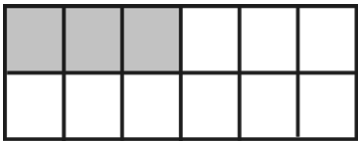 $\frac{}{12}$

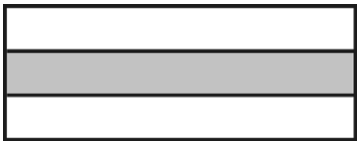 $\frac{}{3}$

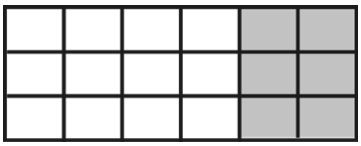 $\frac{}{18}$

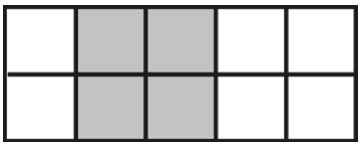 $\frac{}{10}$

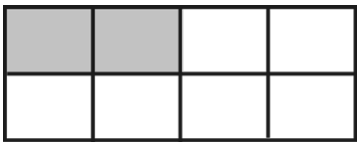 $\frac{}{8}$

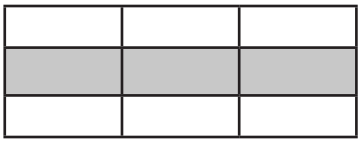 $\frac{}{9}$

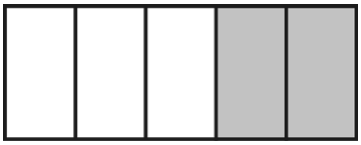 $\frac{}{5}$

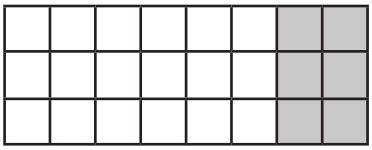 $\frac{}{24}$

Equivalent Fractions

These fractions are equivalent. The rectangles are the same. The amount shaded is equivalent.

$\frac{3}{12}$ 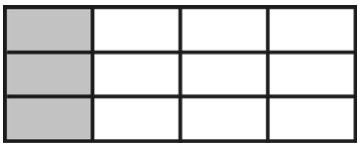 = 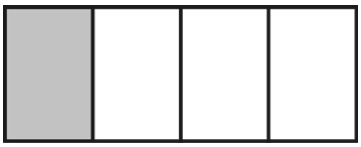 $\frac{1}{4}$

Shade the second shape to be equivalent to the first and write the equivalent fractions.

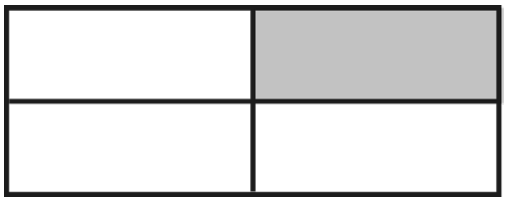 $\frac{1}{4}$ = 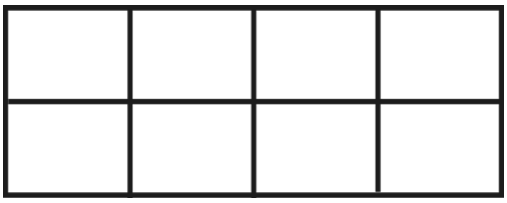 ___

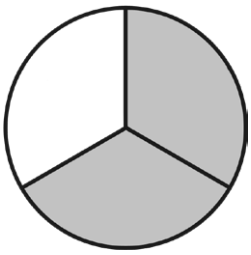 $\frac{}{3}$ = 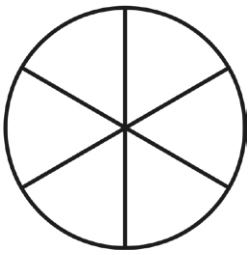 ___

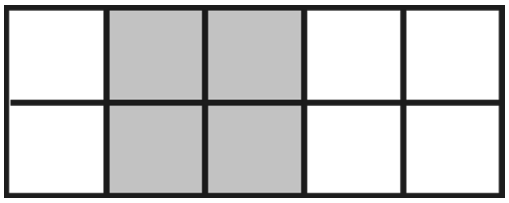 $\frac{}{10}$ = 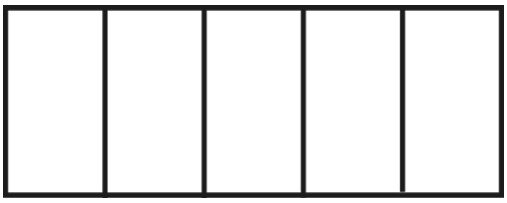 ___

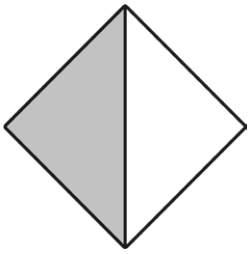 ___ = 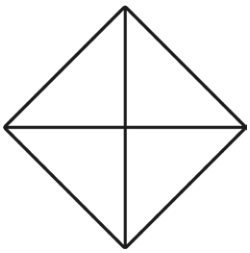 ___

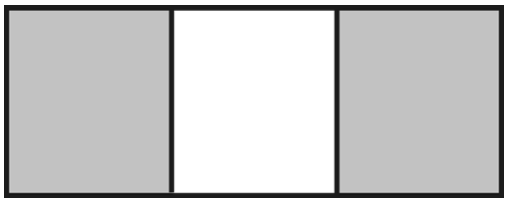 ___ = 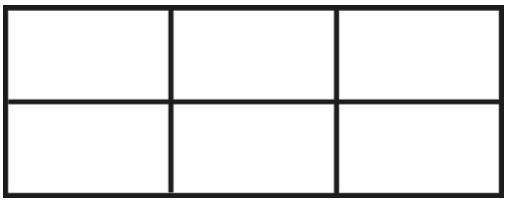 ___

Equivalent Fractions

These fractions are equivalent. The rectangles are the same. The amount shaded is equivalent.

$\frac{4}{6}$ 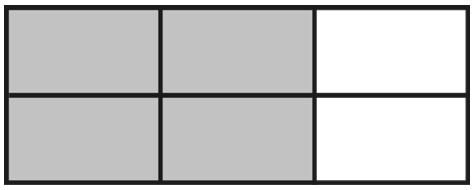 = 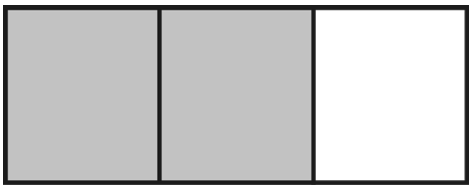 $\frac{2}{3}$

Write the fraction of each shape that is shaded and draw a line to match equivalent fraction.

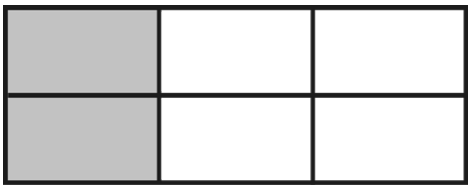 _ _ 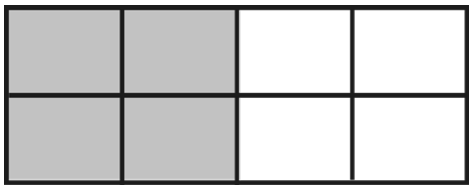

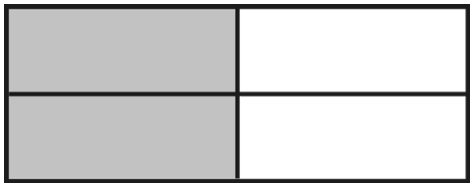 _ _ 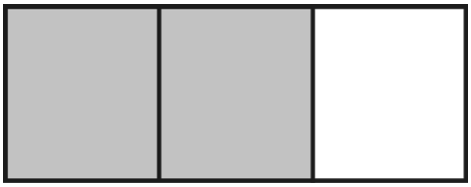

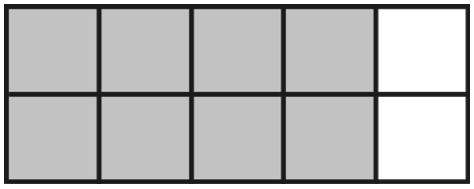 _ _ 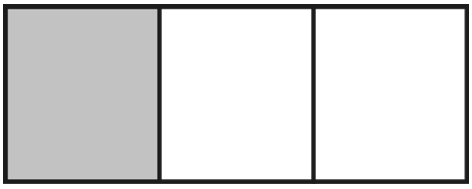

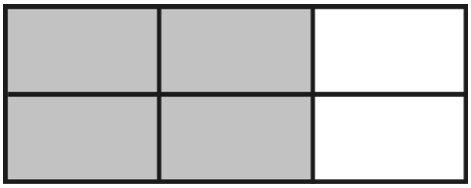 _ _ 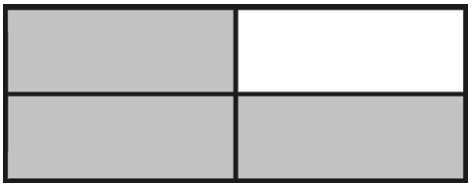

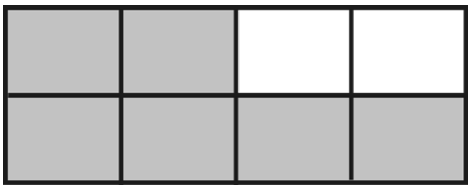 _ _ 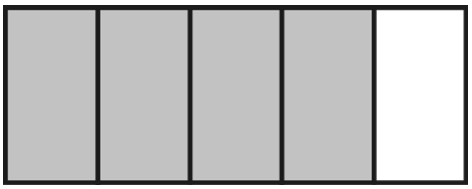

Equivalent Fractions - Answers

These fractions are equivalent. The rectangles are the same. The amount shaded is equivalent.

$\frac{3}{12}$ 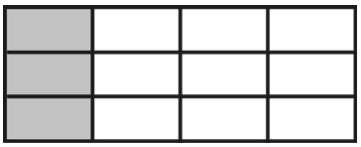 = 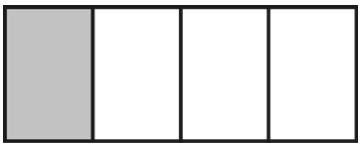 $\frac{1}{4}$

Write the shaded fraction for each rectangle. Cut each section out. Match the rectangles with the equivalent amount shaded and stick each equivalent set together in your book.

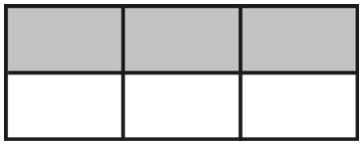 $\frac{3}{6}$

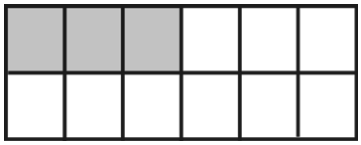 $\frac{3}{12}$

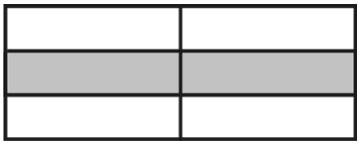 $\frac{2}{6}$

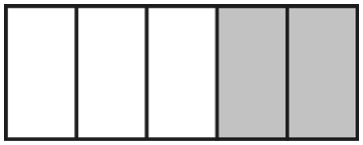 $\frac{2}{5}$

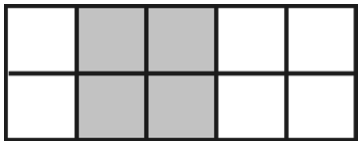 $\frac{4}{10}$

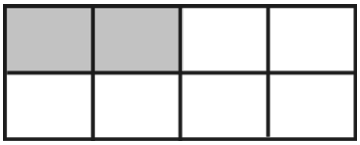 $\frac{2}{8}$

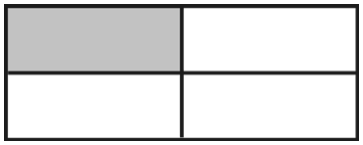 $\frac{1}{4}$

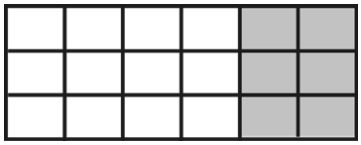 $\frac{6}{18}$

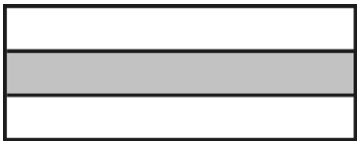 $\frac{1}{3}$

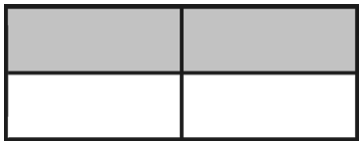 $\frac{2}{4}$

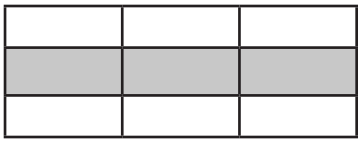 $\frac{3}{9}$

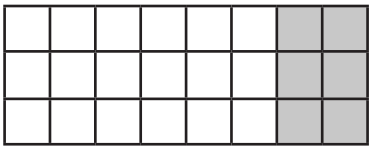 $\frac{6}{24}$

Equivalent Fractions - Answers

These fractions are equivalent. The rectangles are the same. The amount shaded is equivalent.

$\frac{3}{12}$ 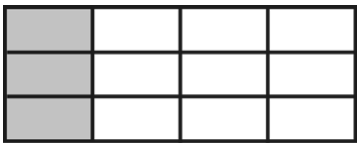 = 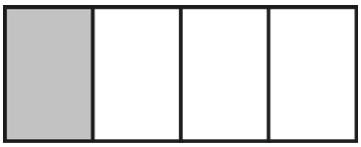 $\frac{1}{4}$

Shade the second shape to be equivalent to the first and write the equivalent fractions.

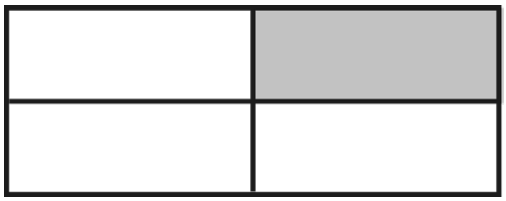 $\frac{1}{4}$ = 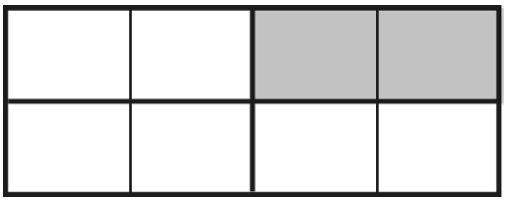 $\frac{2}{8}$

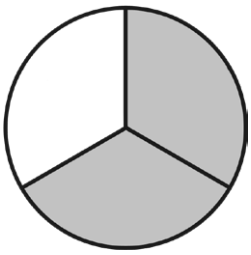 $\frac{2}{3}$ = 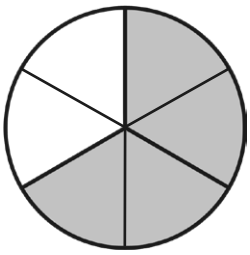 $\frac{4}{6}$

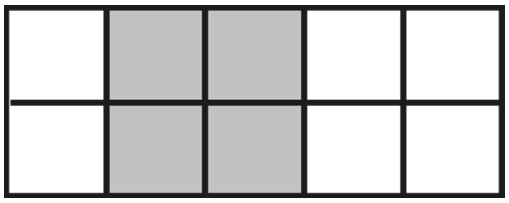 $\frac{4}{10}$ = 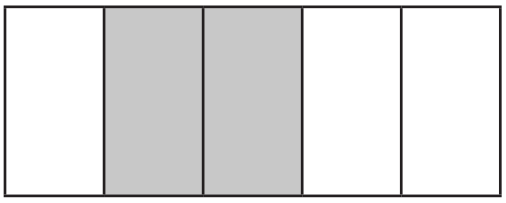 $\frac{2}{5}$

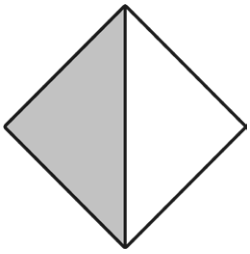 $\frac{1}{2}$ = 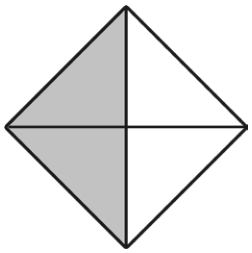 $\frac{2}{4}$

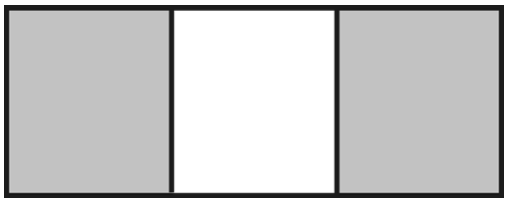 $\frac{2}{3}$ = 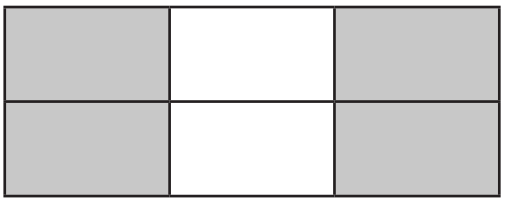 $\frac{4}{6}$

Equivalent Fractions - Answers

These fractions are equivalent. The rectangles are the same. The amount shaded is equivalent.

$\frac{4}{6}$ 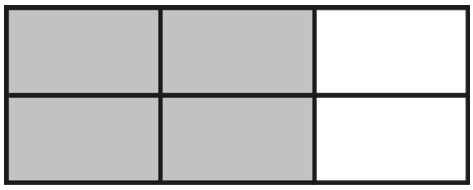 = 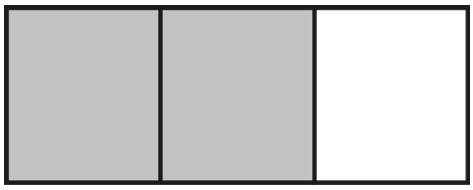 $\frac{2}{3}$

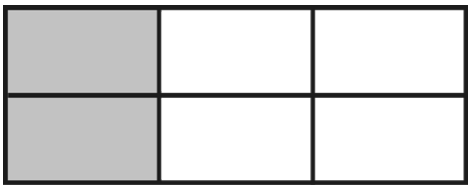

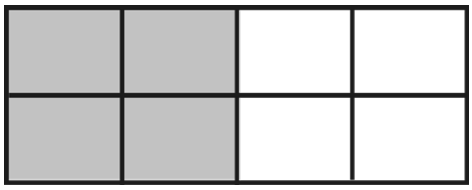

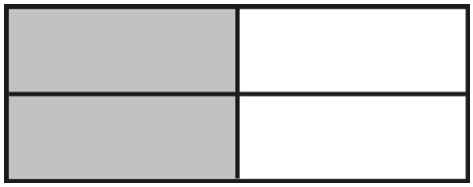

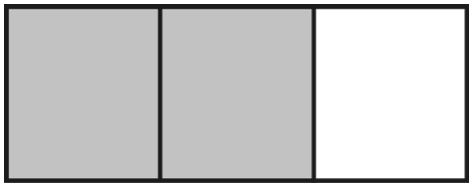

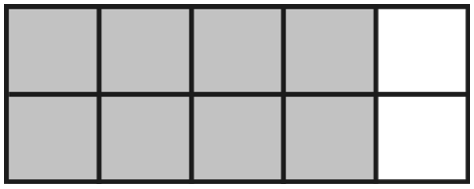

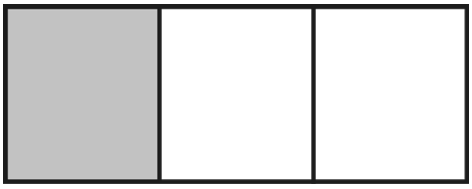

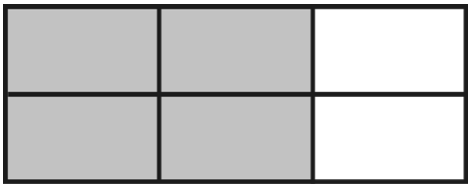

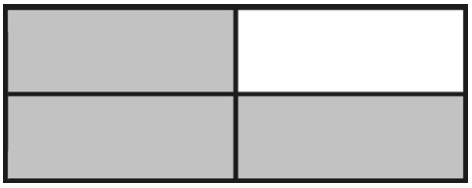

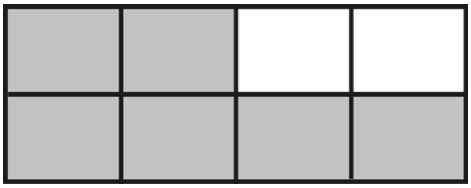

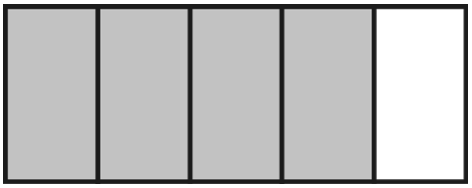

Write the fraction of each shape that is shaded and draw a line to match equivalent fraction.

$\frac{2}{6}$ $\frac{2}{4}$ $\frac{8}{10}$ $\frac{4}{6}$ $\frac{6}{8}$

$\frac{4}{8}$ $\frac{2}{3}$ $\frac{1}{3}$ $\frac{3}{4}$ $\frac{4}{5}$