Using a Number Line

Draw arrows to show where the numbers belong on the number lines.
The first one has been done for you.

28

20 30

45

40 50

62

60 70

36

30 40

99

90 100

51

50 60

Parents: When children understand place value and the relative size of numbers in comparison with one another, they will be able to make a good estimate of where numbers would exist on a blank number line. To support your child, look at the numbers 0 to 10 written in a line, and think about where each digit comes in relation to the others.

Using a Number Line

Draw arrows to show where the numbers belong on the number lines.
The first one has been done for you.

28

20 30

45

40 50

62

60 70

40

35 45

99

90 100

51

47 57

Parents: When children understand place value and the relative size of numbers in comparison with one another, they will be able to make a good estimate of where numbers would exist on a blank number line. To support your child, look at the numbers 0 to 10 written in a line, and think about where each digit comes in relation to the others.

Using a Number Line

1.

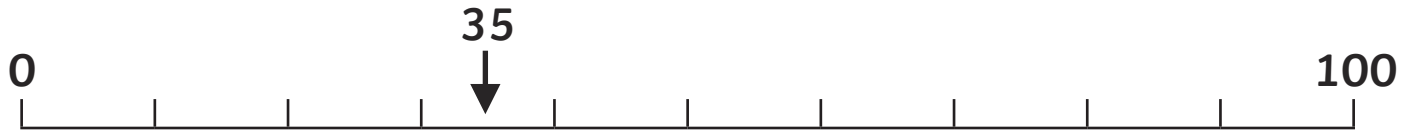

Draw arrows to show where the numbers belong on this number line.
   The first one has been done for you.

35, 62, 3, 95, 27

2.

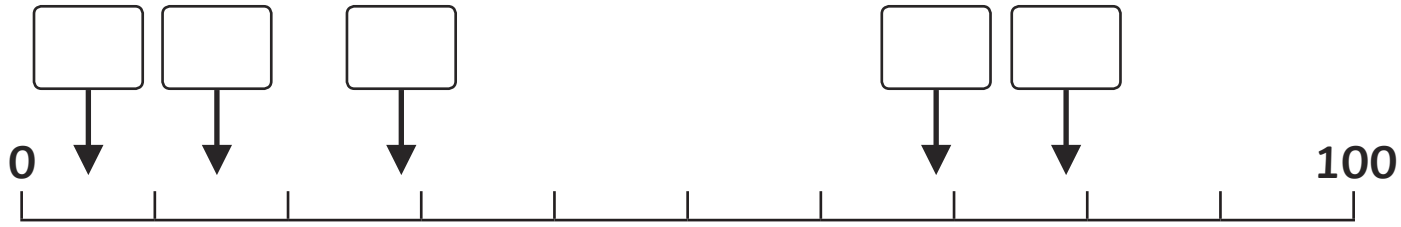

Where are the arrows pointing to on this line?
   Give an approximate answer.

3.

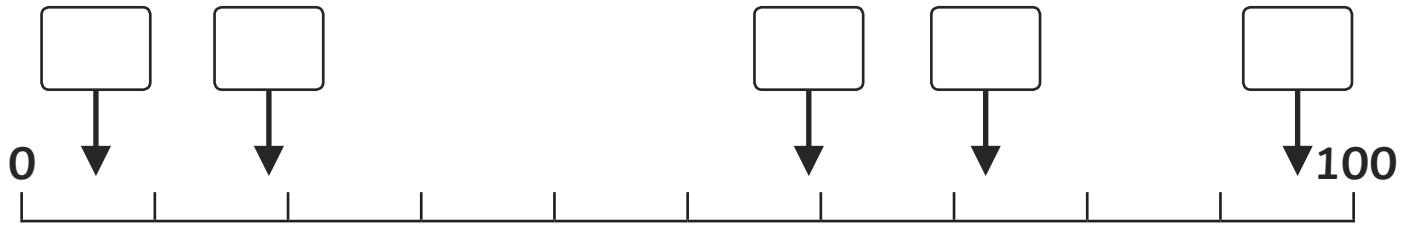

Where are the arrows pointing to on this line?
   Give an approximate answer.

Parents: When children understand place value and the relative size of numbers in comparison with one another, they will be able to make a good estimate of where numbers would exist on a blank number line. To support your child, look at the numbers 0 to 10 written in a line, and think about where each digit comes in relation to the others.

Using a Number Line **Answers**

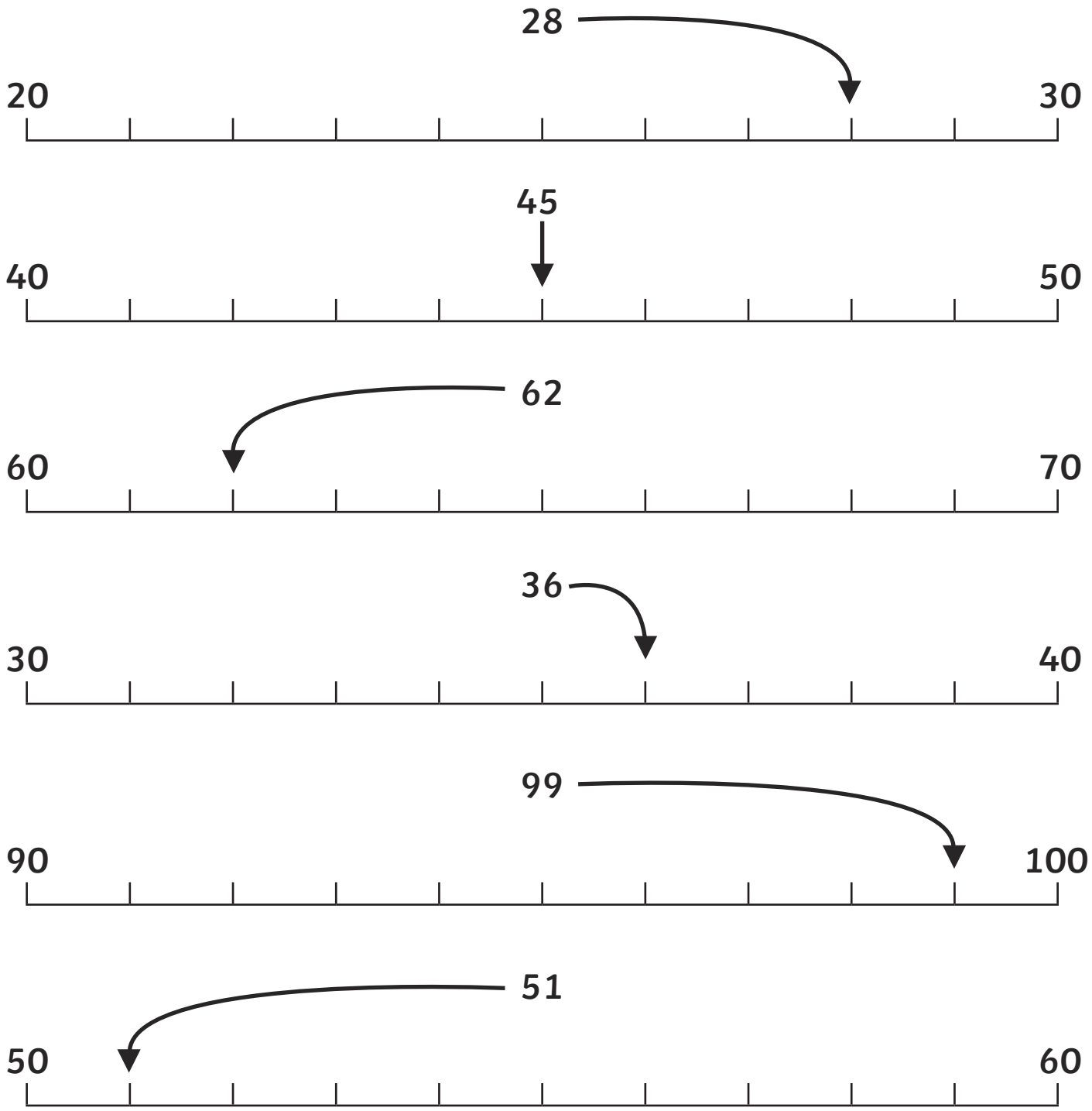

Draw arrows to show where the numbers belong on the number lines.
The first one has been done for you.

Using a Number Line **Answers**

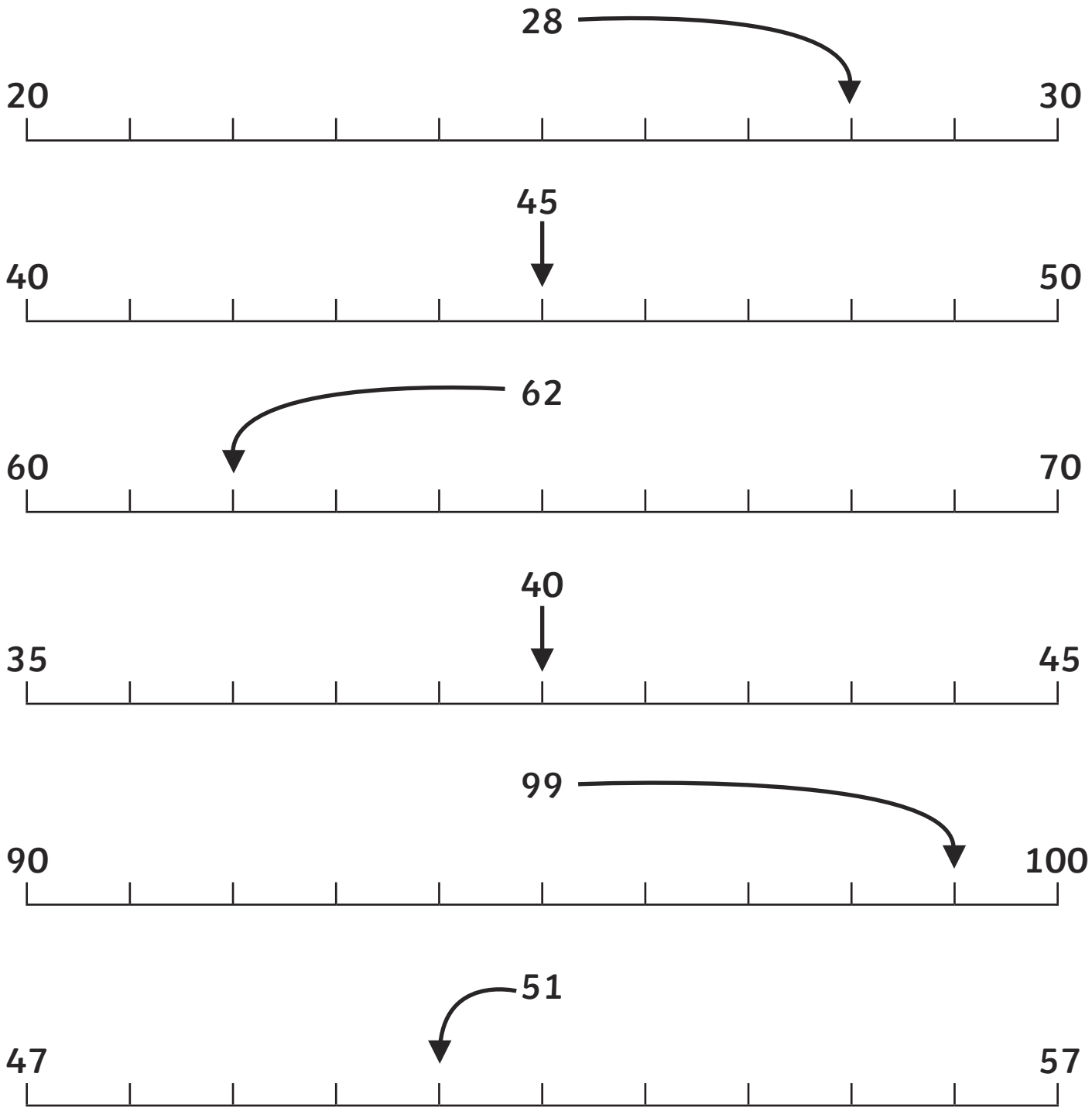

Draw arrows to show where the numbers belong on the number lines.
The first one has been done for you.

Using a Number Line **Answers**

1.

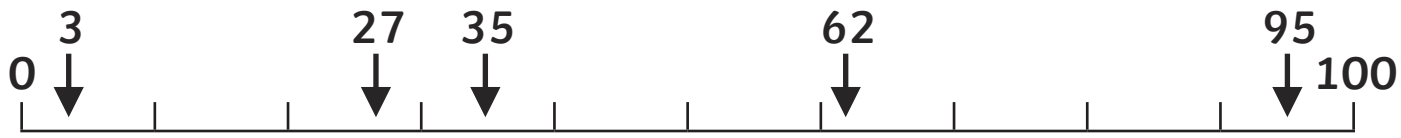

Draw arrows to show where the numbers belong on this number line.
   The first one has been done for you.

35, 62, 3, 95, 27

2.

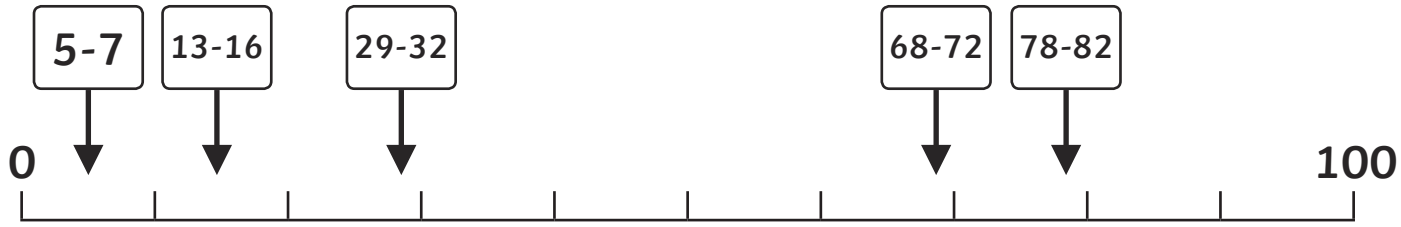

Where are the arrows pointing to on this line?
   Give an approximate answer.

3.

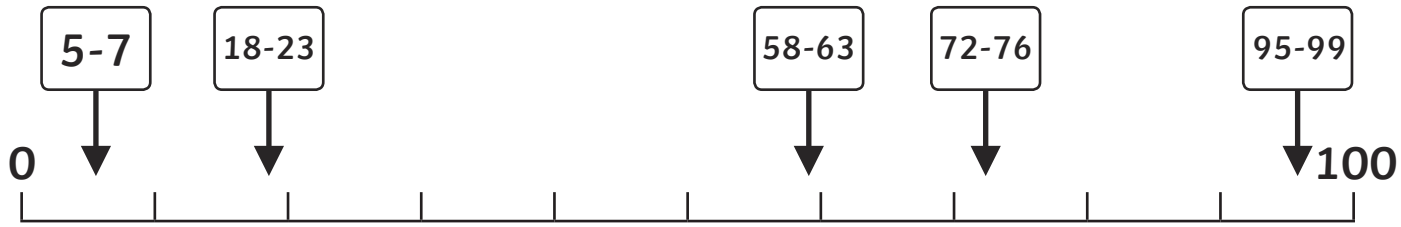

Where are the arrows pointing to on this line?
   Give an approximate answer.